OCR
RECOGNISING ACHIEVEMENT

Wednesday 23 January 2013 – Afternoon

A2 GCE GEOGRAPHY

F763/01/I/2 Global Issues

INSERT 2 – RESOURCE BOOKLET

Duration: 2 hours 30 minutes

F 7 2 1 7 0 1 1 3

INFORMATION FOR CANDIDATES

- This document consists of **8** pages. Any blank pages are indicated.

INSTRUCTION TO EXAMS OFFICER / INVIGILATOR

- Do not send this Insert for marking; it should be retained in the centre or recycled. Please contact OCR Copyright should you wish to re-use this document.

© OCR 2013 [L/500/8458]
DC (RW/SW) 56658/2

OCR is an exempt Charity

Earth hazards

Fig. 1

A classification of mass movements

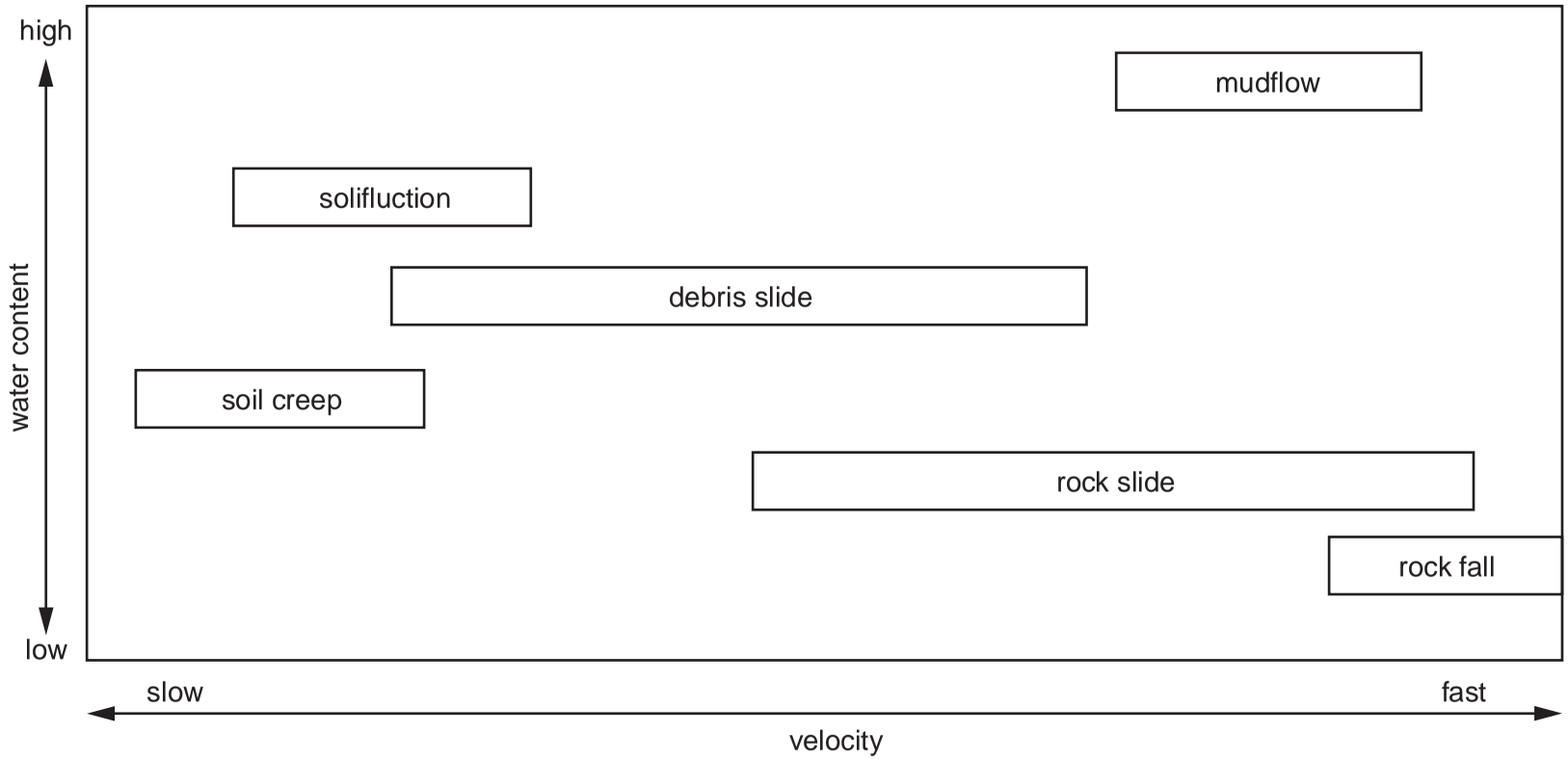

© OCR 2013

Ecosystems and environments under threat

Fig. 2

Areas at risk of environmental degradation

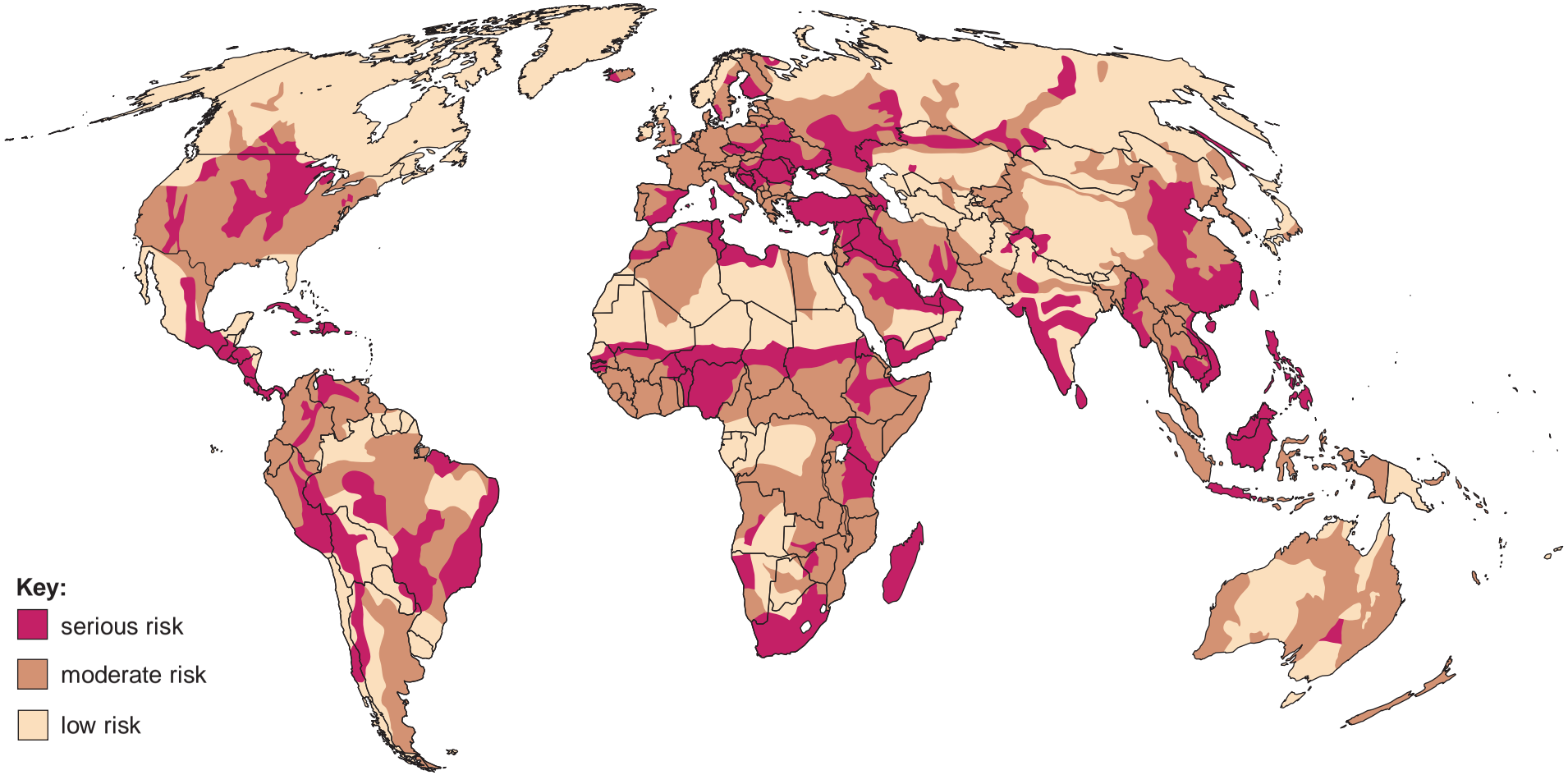

© OCR 2013

Turn over

PMT

Climatic hazards

Fig. 3

Anticyclonic conditions over a large urban area

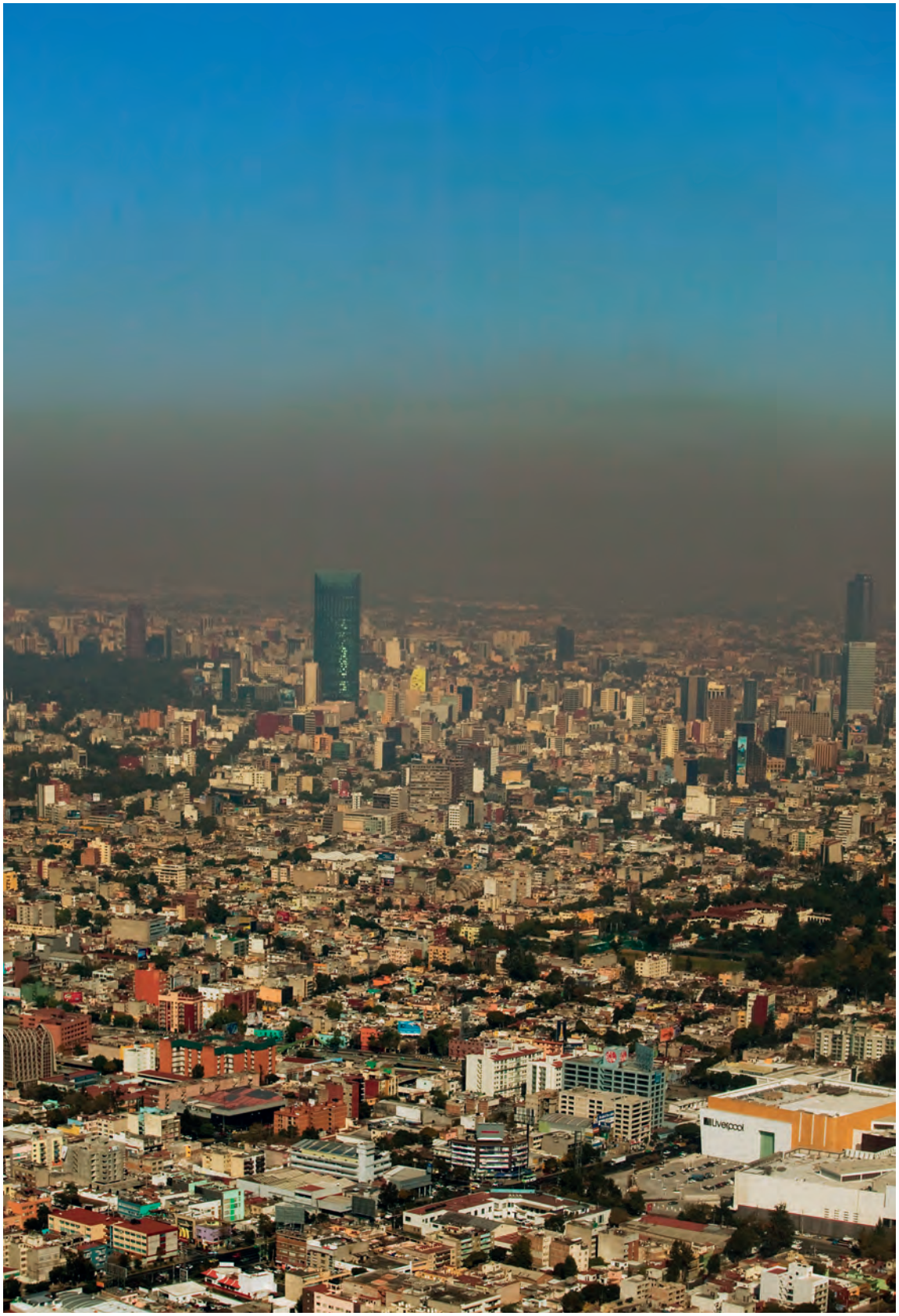

© OCR 2013

Population and resources

Fig. 4

An abandoned mine near Iquique, Chile

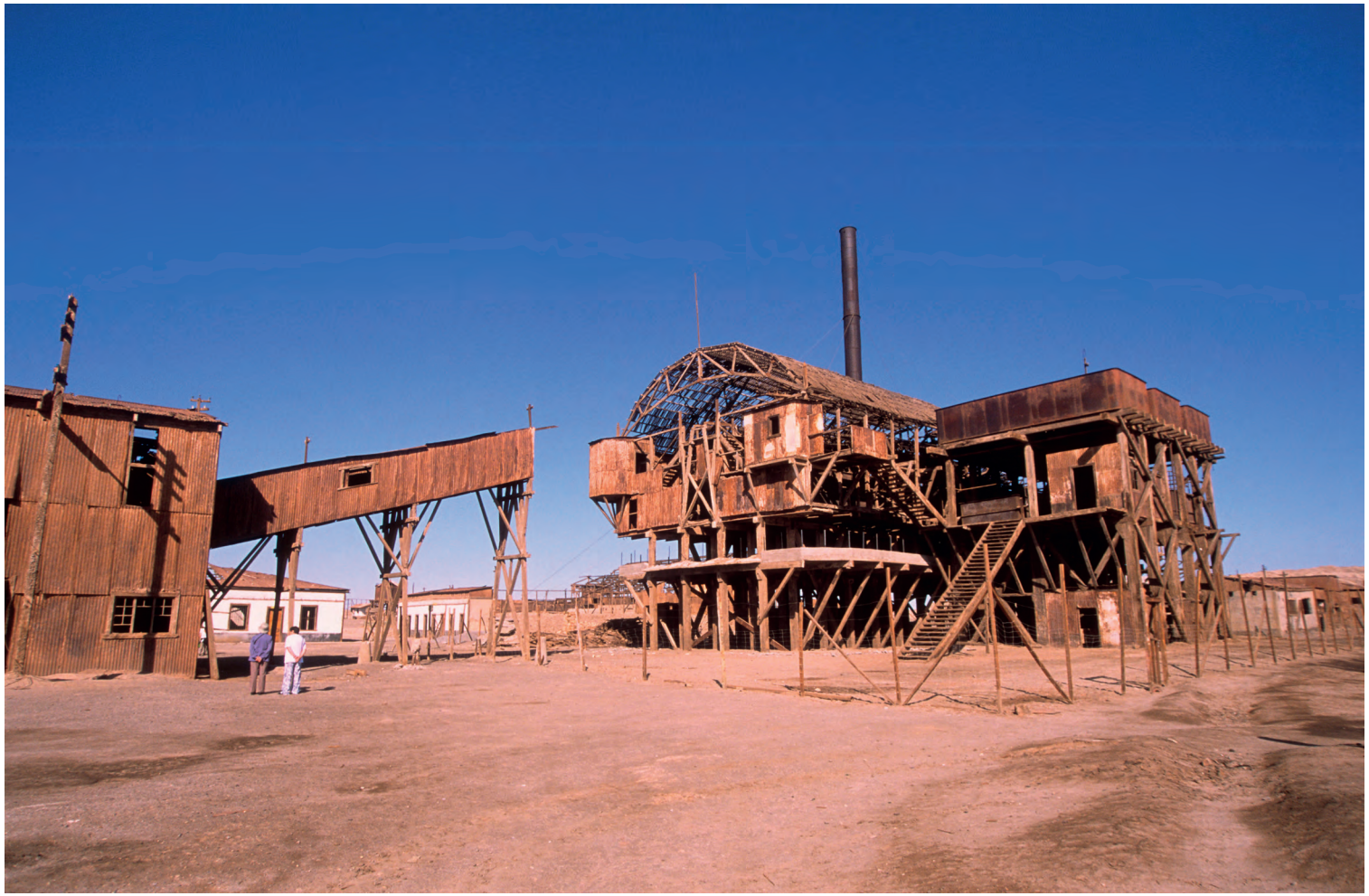

© OCR 2013

PMT

Globalisation

Fig. 5

An extract adapted from a text on globalisation

As regions and countries become increasingly interdependent, governments find themselves dealing with the consequences of globalisation. Changes taking place in how the global economy operates have contrasting impacts on different locations. Some countries seem to receive considerable benefits from globalisation, while others struggle to make much progress, economically or socially. And it is a complicated picture as the effects of globalisation vary within a country, for example between metropolitan areas and rural regions.

© OCR 2013

Development and inequalities

Fig. 6

A cartoon about global inequalities

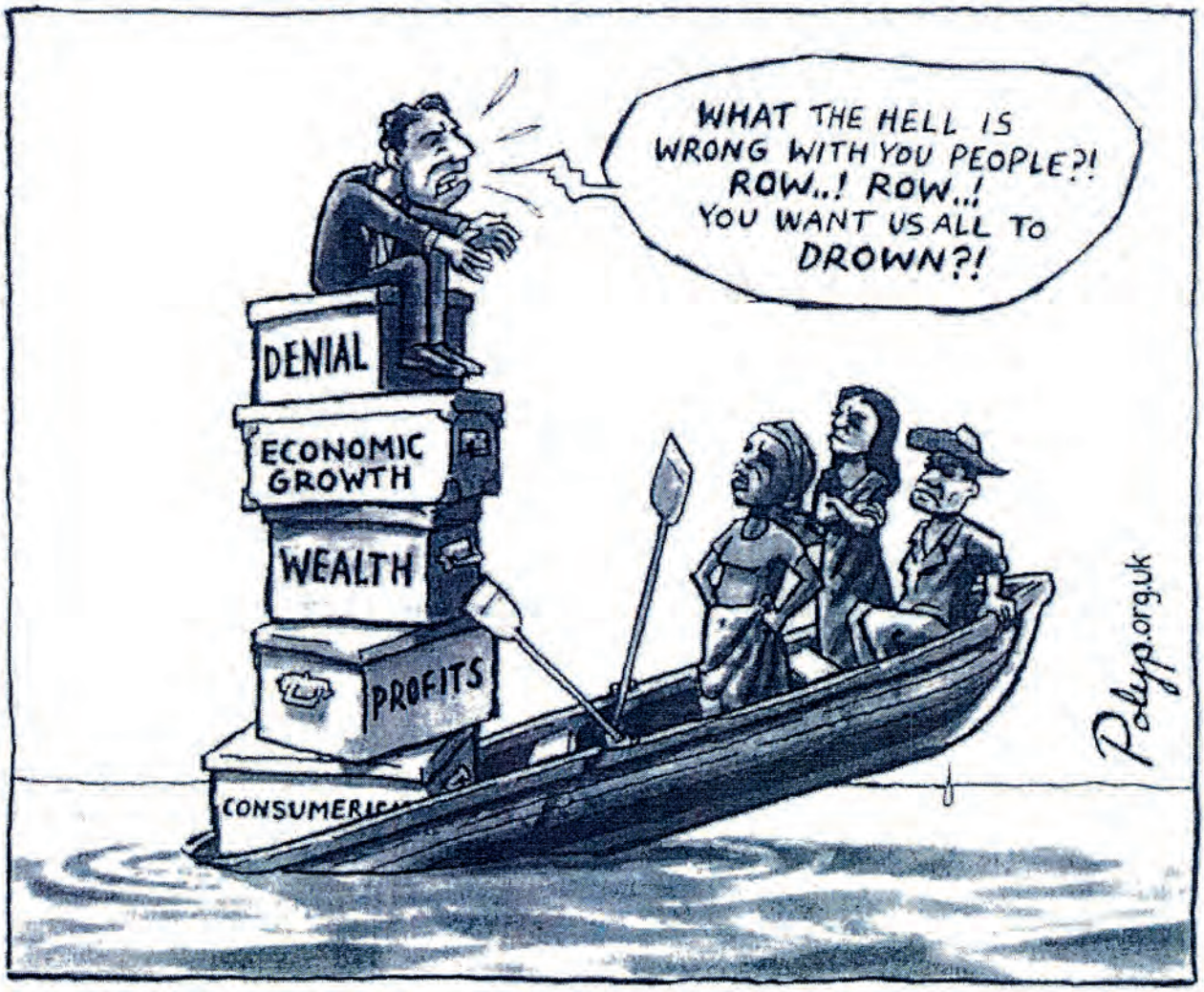

OCR
RECOGNISING ACHIEVEMENT

Copyright Information

OCR is committed to seeking permission to reproduce all third-party content that it uses in its assessment materials. OCR has attempted to identify and contact all copyright holders whose work is used in this paper. To avoid the issue of disclosure of answer-related information to candidates, all copyright acknowledgements are reproduced in the OCR Copyright Acknowledgements Booklet. This is produced for each series of examinations and is freely available to download from our public website (www.ocr.org.uk) after the live examination series.

If OCR has unwittingly failed to correctly acknowledge or clear any third-party content in this assessment material, OCR will be happy to correct its mistake at the earliest possible opportunity.

For queries or further information please contact the Copyright Team, First Floor, 9 Hills Road, Cambridge CB2 1GE.

OCR is part of the Cambridge Assessment Group; Cambridge Assessment is the brand name of University of Cambridge Local Examinations Syndicate (UCLES), which is itself a department of the University of Cambridge.

© OCR 2013